Niveau 1

Nombre mystère

Numération : Se repérer sur une droite graduée

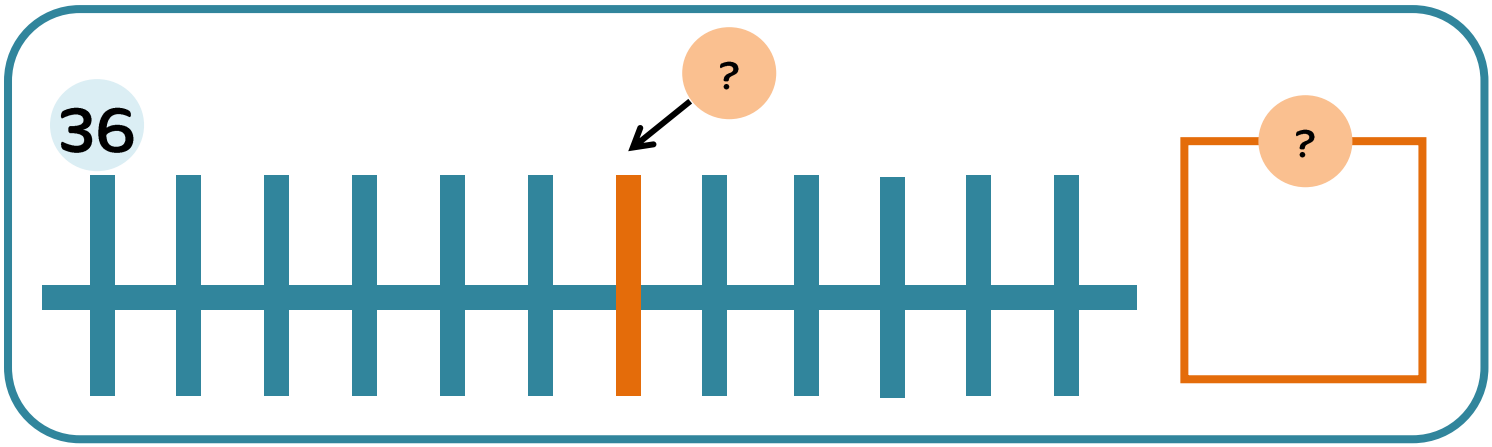

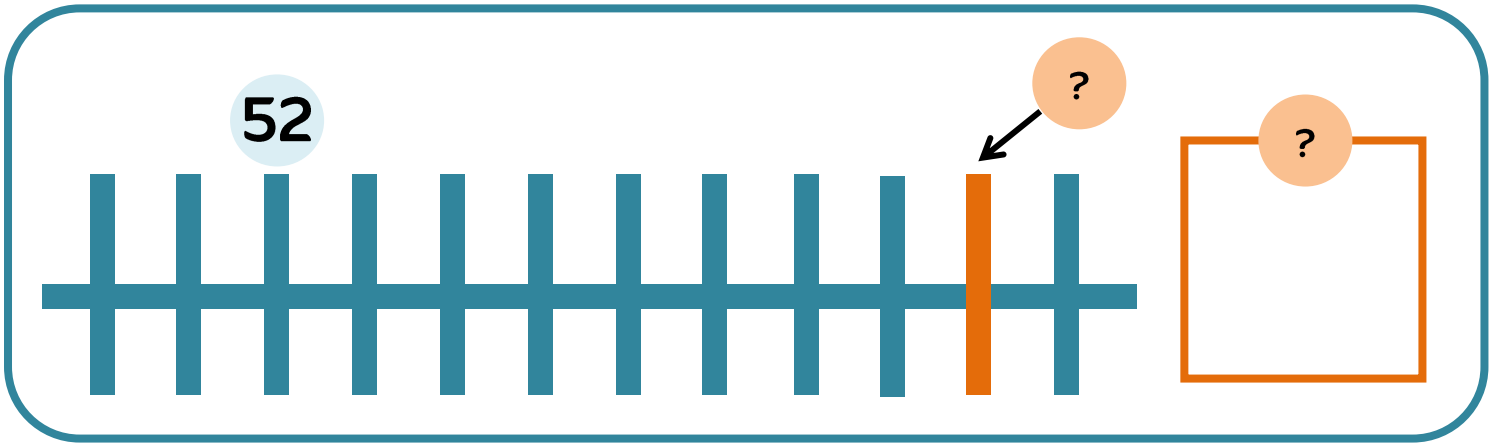

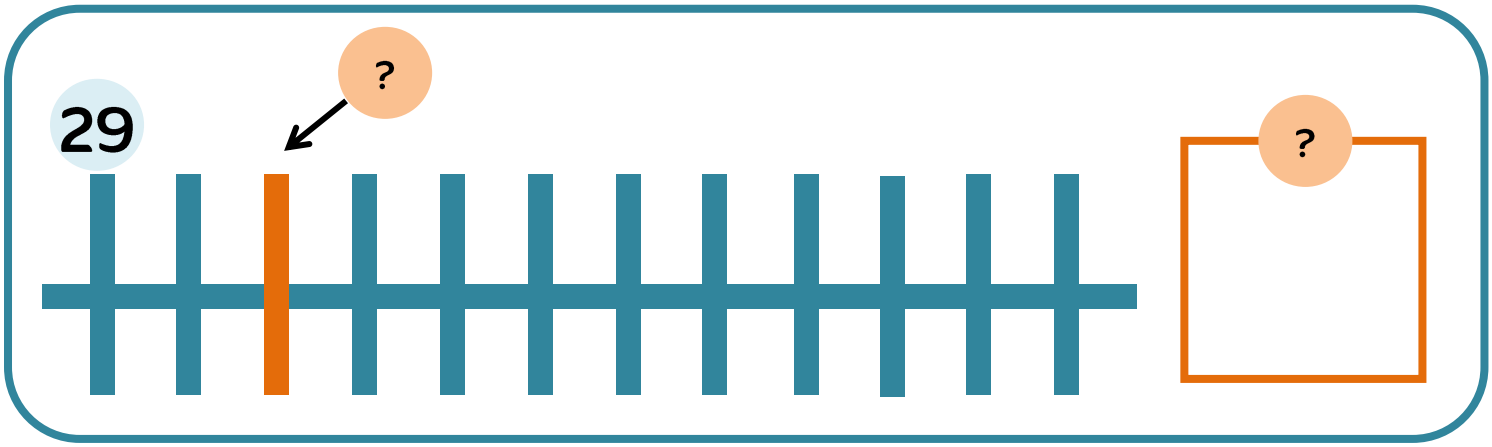

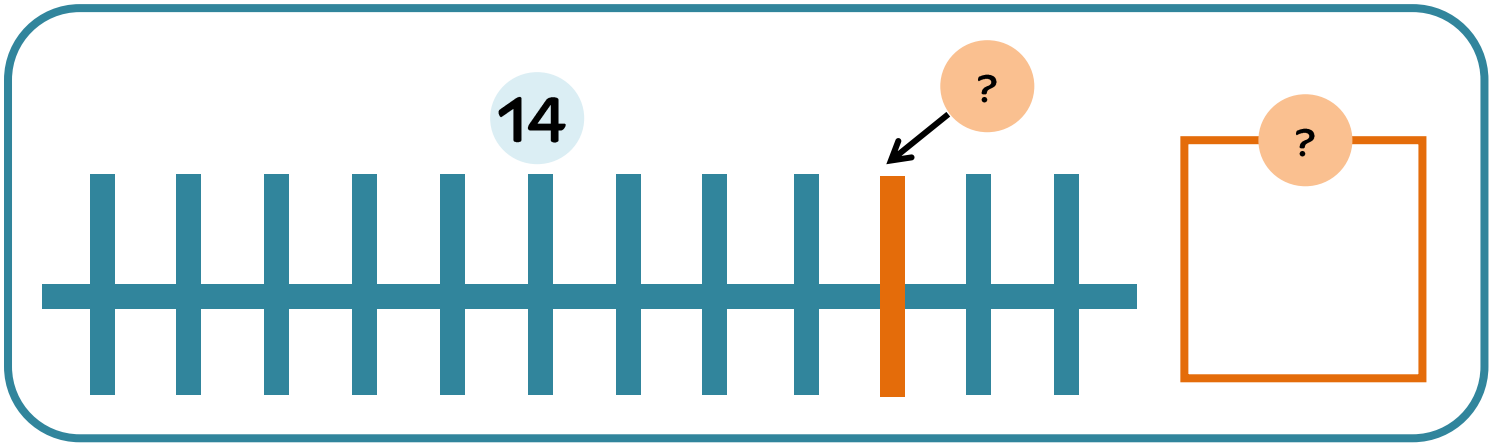

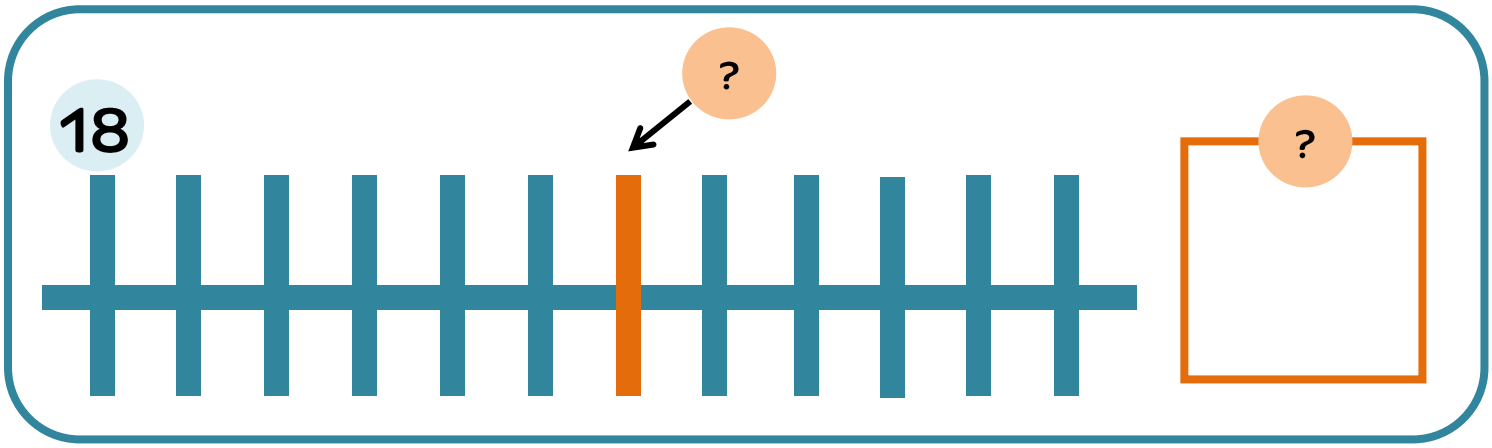

Trouve le nombre mystère sur chaque droite graduée.

18
?
?

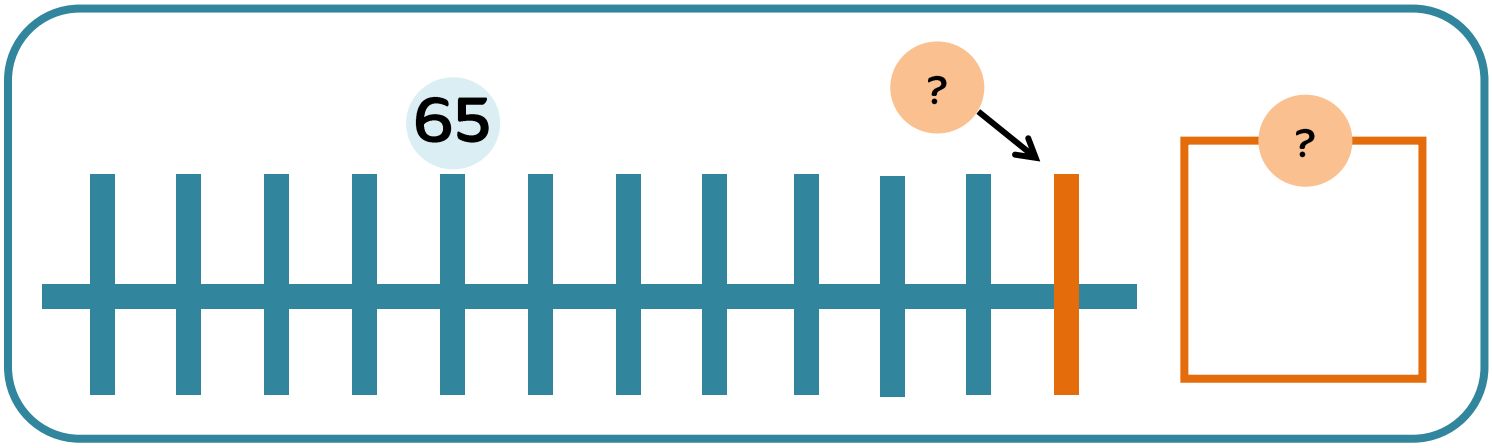
65
?
?

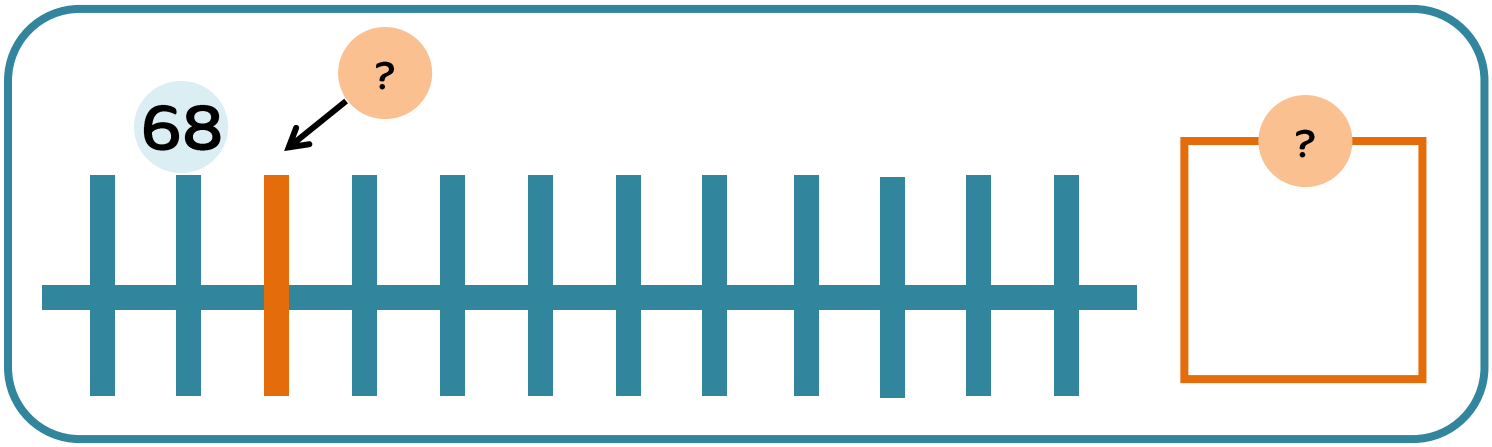
68
?
?

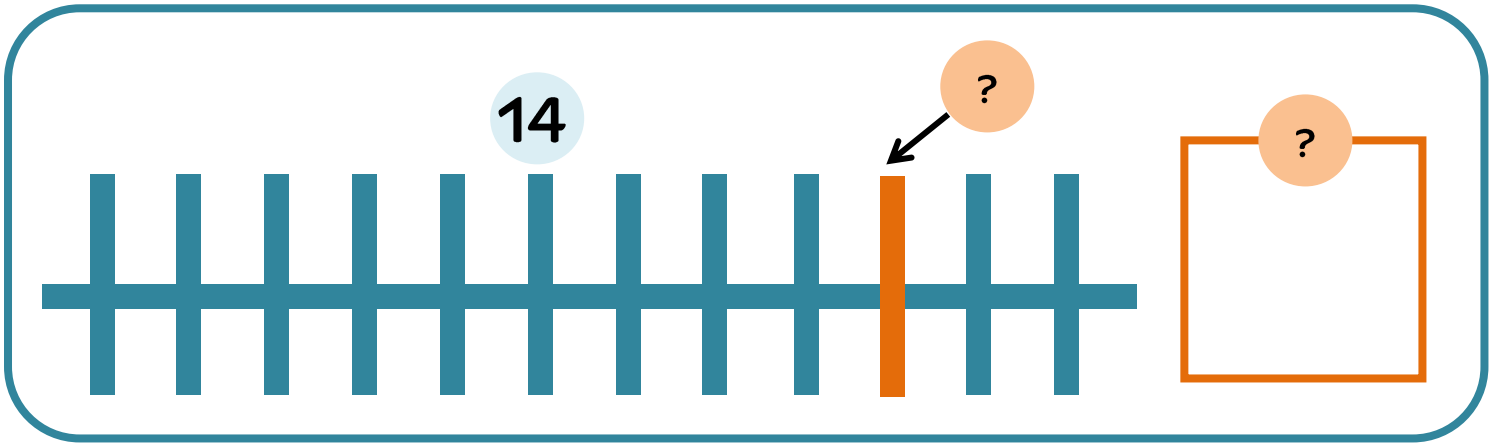
14
?
?

Niveau 2

Nombre mystère

Numération : Se repérer sur une droite graduée

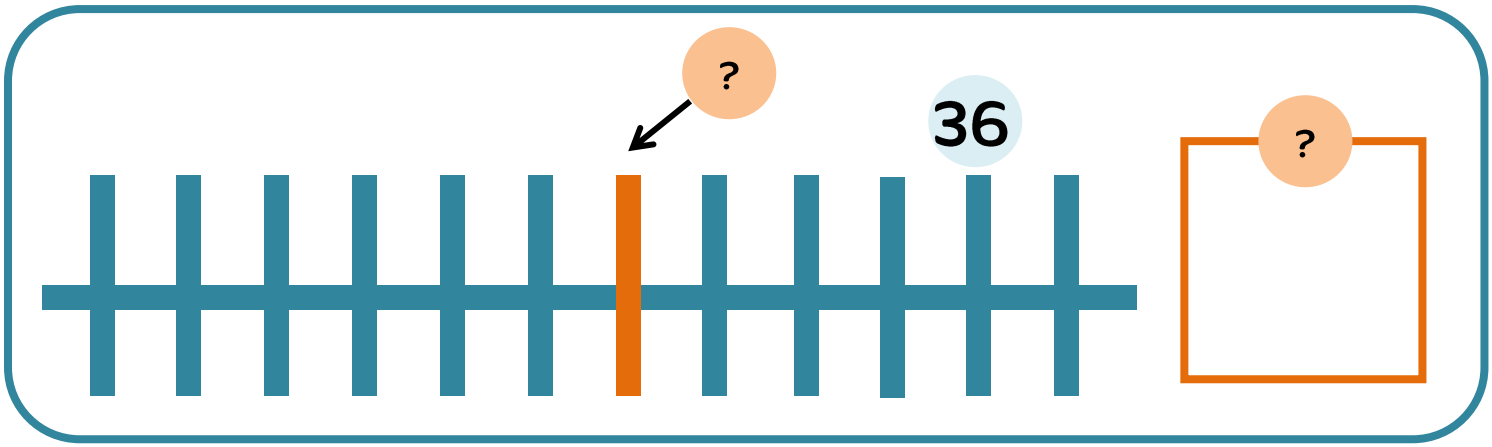

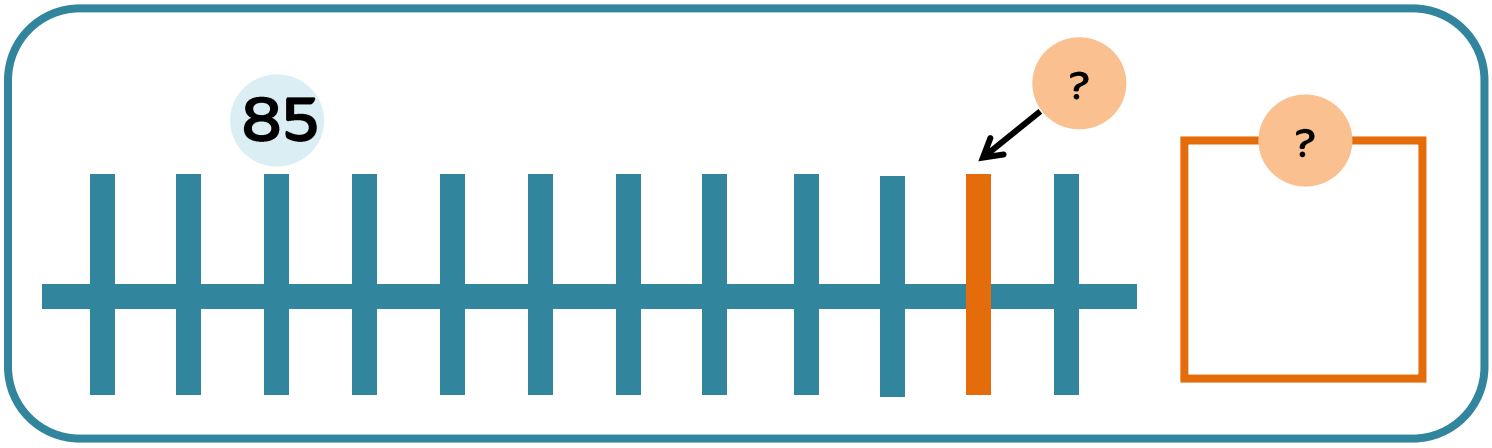

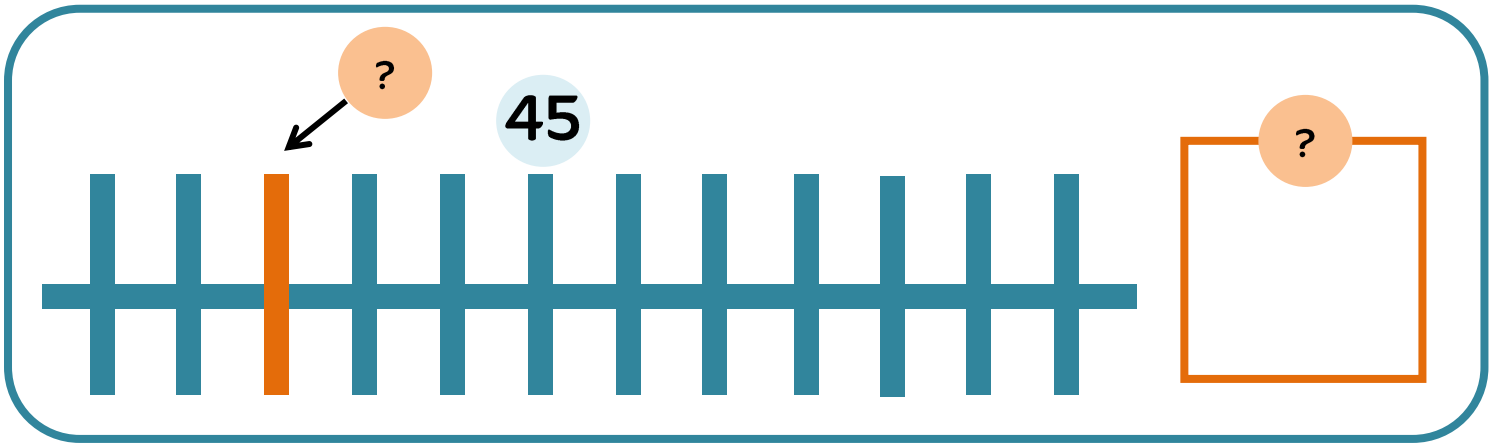

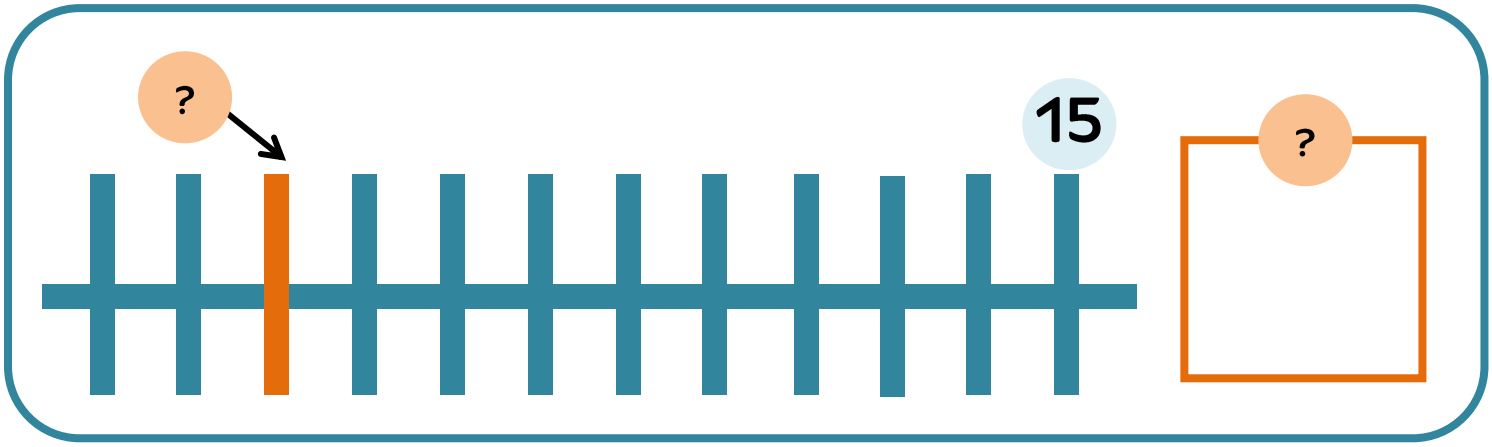

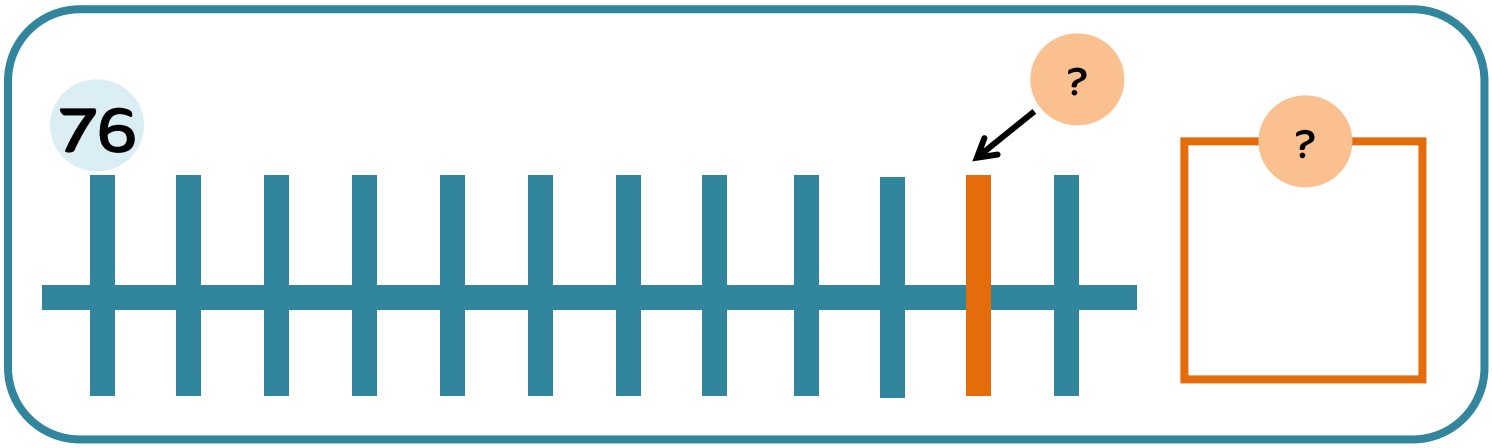

Trouve le nombre mystère sur chaque droite graduée.

76

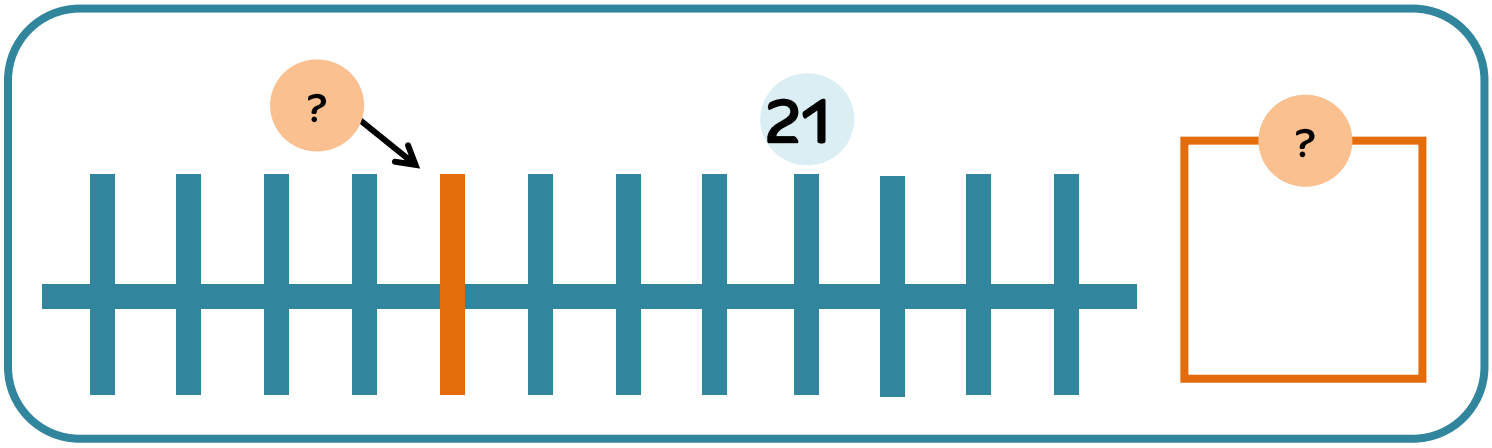

?
?

?
21

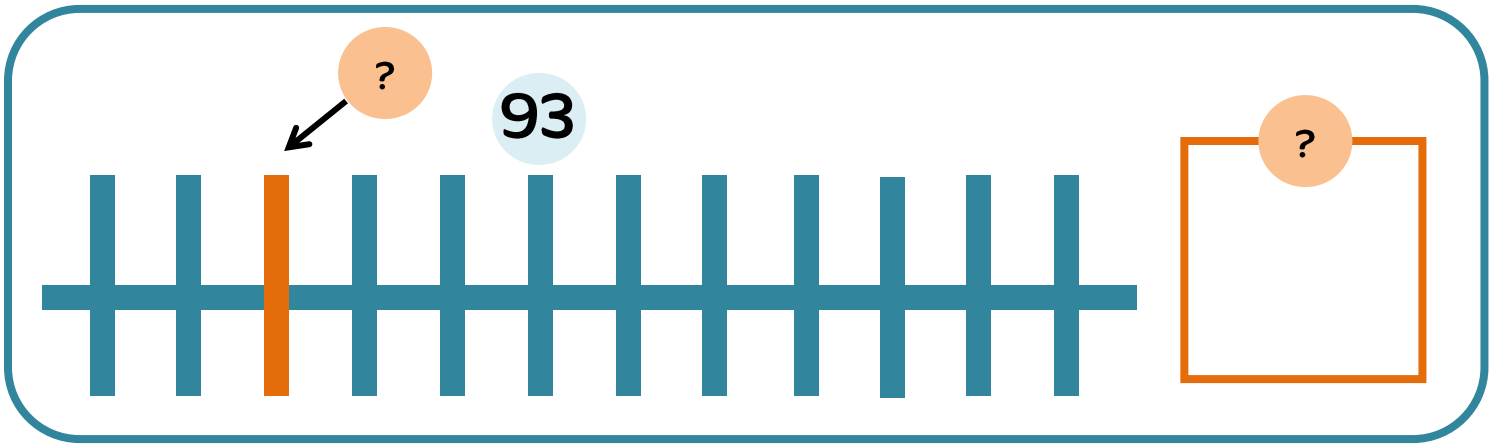

?

?
93

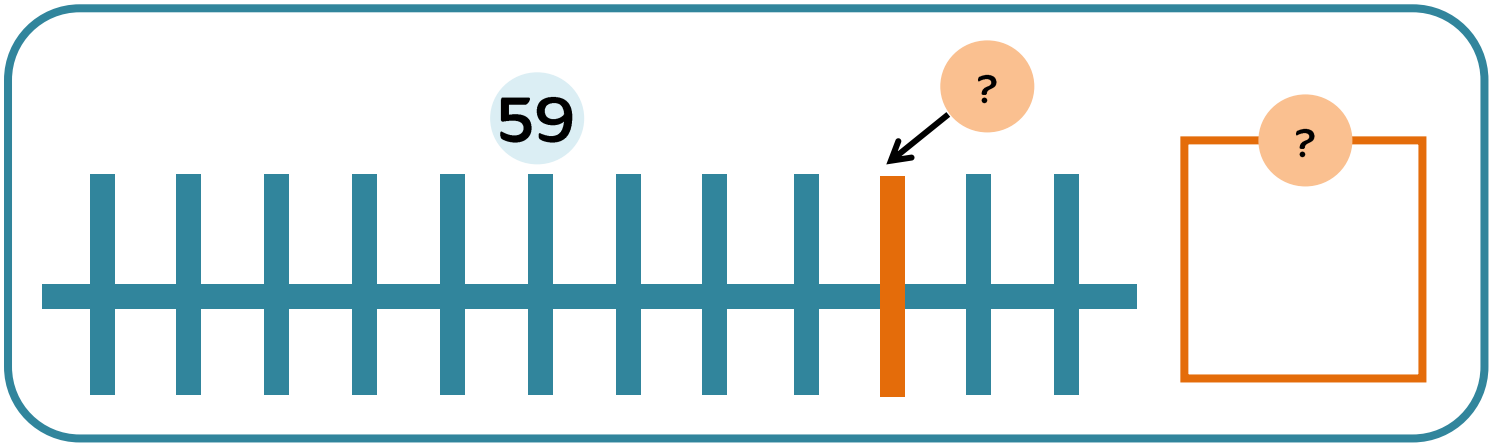

?

59
?
?